Estimating Distance (American)

Name:

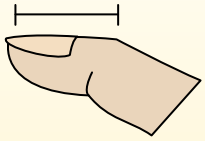

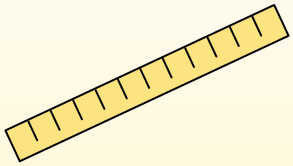

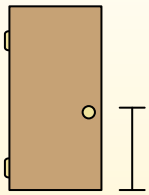

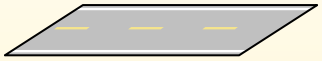

Determine which letter best represents the length / height.

Inch (in)	Foot (ft)	Yard (yd)	Mile (mi)
An inch is about the distance of the last joint of your finger.	A foot is 12 inches. The length of a ruler.	1 yard is the same as 3 feet. From the floor to a door knob is about 1 yard.	A mile is 5,280 feet. Most major roads are at least a mile long.

1)

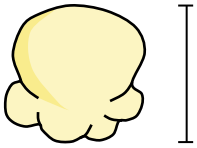

Popcorn
A. 1 inch
B. 3 feet
C. 1 mile
D. 7 inches

2)

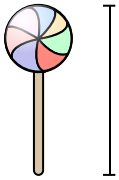

Lollipop
A. 1 mile
B. 1 foot
C. 5 inches
D. 3 inches

3)

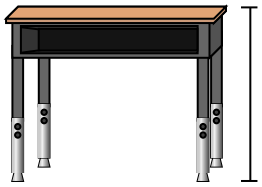

Desk
A. 2 yards
B. 2 feet
C. 11 inches
D. 6 inches

4)

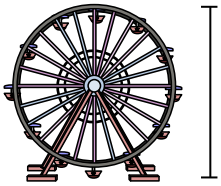

Ferris Wheel
A. 6 yards
B. 1 mile
C. 75 feet
D. 100 inches

5)

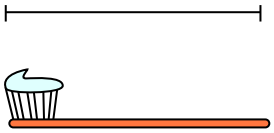

Toothbrush
A. 10 feet
B. 1 yard
C. 7 inches
D. 4 inches

6)

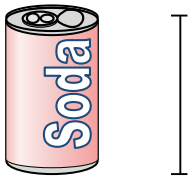

Can of Soda
A. 1 yard
B. 4 inches
C. 1 foot
D. 1 inch

7)

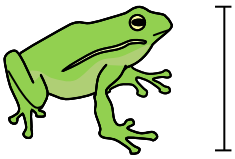

Frog
A. 2 feet
B. 1 foot
C. 3 inches
D. 9 inches

8)

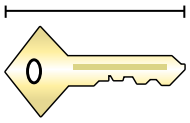

Key
A. 5 feet
B. 2 inches
C. 6 inches
D. 2 yards

9)

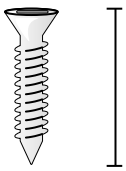

Screw
A. 1 yard
B. 10 inches
C. 8 inches
D. 1 inch

Answers

1. _____
2. _____
3. _____
4. _____
5. _____
6. _____
7. _____
8. _____
9. _____

1-9	89	78	67	56	44	33	22	11	0

Estimating Distance (American) Name: **Answer Key**

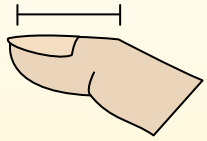

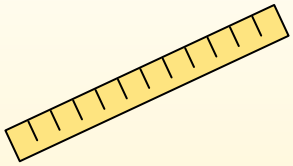

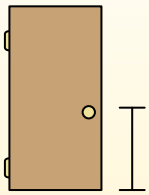

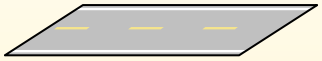

Determine which letter best represents the length / height.

Inch (in)	Foot (ft)	Yard (yd)	Mile (mi)
An inch is about the distance of the last joint of your finger.	A foot is 12 inches. The length of a ruler.	1 yard is the same as 3 feet. From the floor to a door knob is about 1 yard.	A mile is 5,280 feet. Most major roads are at least a mile long.

1)

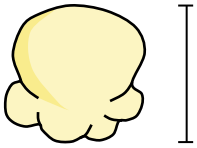

Popcorn
A. 1 inch
B. 3 feet
C. 1 mile
D. 7 inches

2)

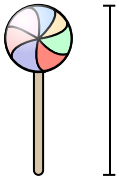

Lollipop
A. 1 mile
B. 1 foot
C. 5 inches
D. 3 inches

3)

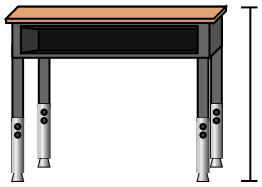

Desk
A. 2 yards
B. 2 feet
C. 11 inches
D. 6 inches

4)

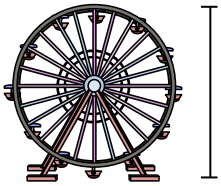

Ferris Wheel
A. 6 yards
B. 1 mile
C. 75 feet
D. 100 inches

5)

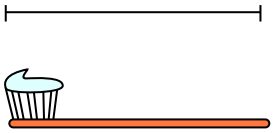

Toothbrush
A. 10 feet
B. 1 yard
C. 7 inches
D. 4 inches

6)

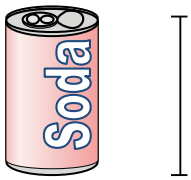

Can of Soda
A. 1 yard
B. 4 inches
C. 1 foot
D. 1 inch

7)

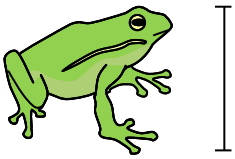

Frog
A. 2 feet
B. 1 foot
C. 3 inches
D. 9 inches

8)

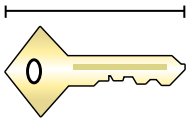

Key
A. 5 feet
B. 2 inches
C. 6 inches
D. 2 yards

9)

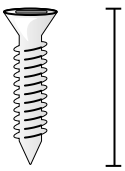

Screw
A. 1 yard
B. 10 inches
C. 8 inches
D. 1 inch

Answers

1. A
2. C
3. B
4. C
5. C
6. B
7. C
8. B
9. D

1-9	89	78	67	56	44	33	22	11	0